PRACTICE WITH READING MEASURING DEVICES WORKSHEET

Part 1 - What are the readings on these metric rulers? Be sure to include units with your answers.

1.)

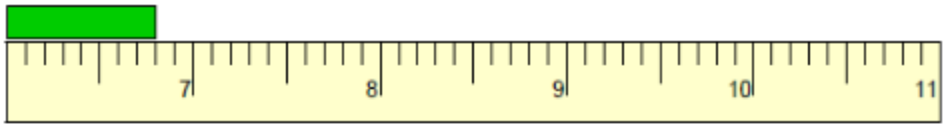

2.)

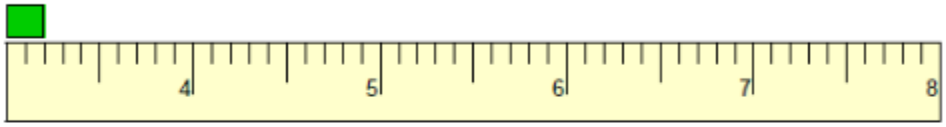

3.)

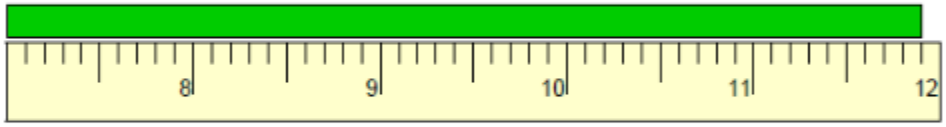

4.)

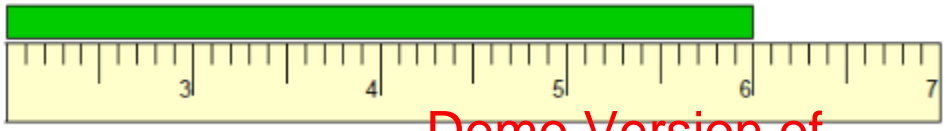

5.)

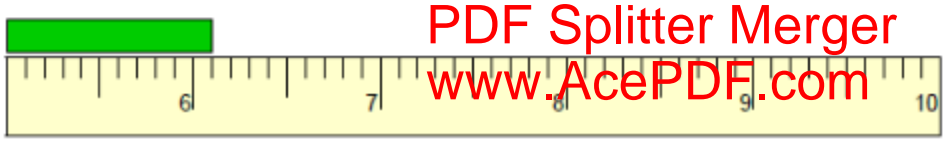

Demo Version of
PDF Splitter Merger
www.AcePDF.com

Part 2 – What are the readings on these graduated cylinders? Be sure to include units with your answers.

6.)

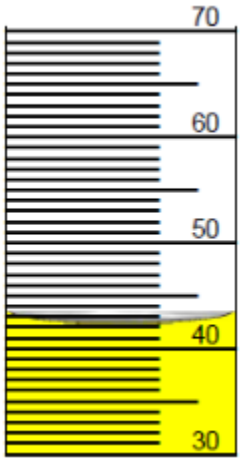

7.)

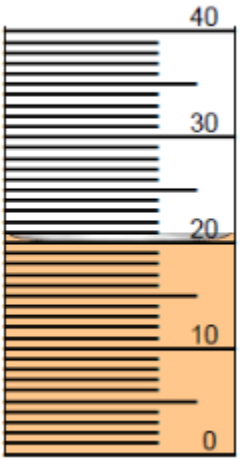

8.)

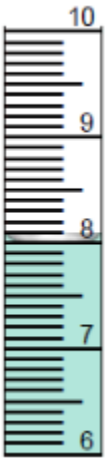

9.)

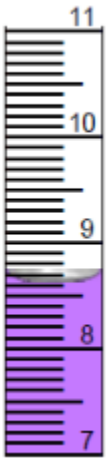

Rulers, graduated cylinders, and thermometers on "Practice With Reading Measuring Devices Worksheet" are from math-aids.com

10.)

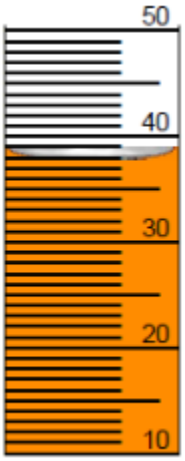

11.)

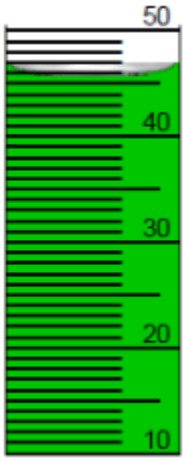

12.)

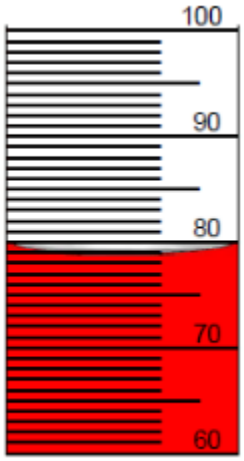

13.)

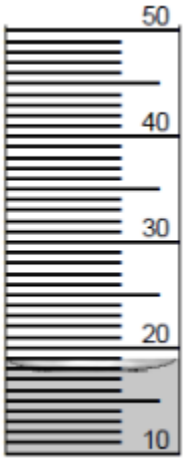

Demo Version of
PDF Splitter Merger
www.AcePDF.com

Part 3 – What are the readings on these thermometers? Be sure to include units with your answers.

14.)

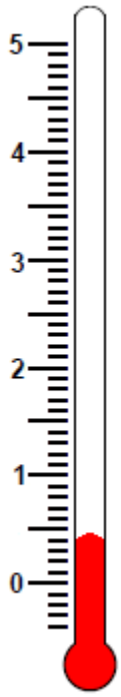

15.)

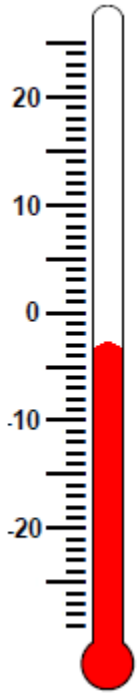

16.)

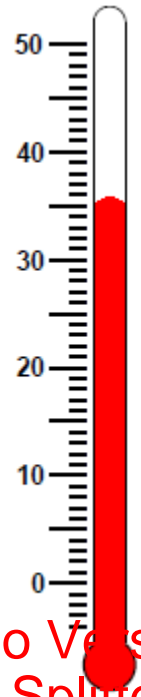

17.)

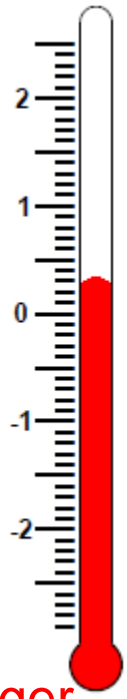

Demo Version of
PDF Splitter Merger
www.AcePDF.com

Part 4 – What are the readings on these triple beam balances? Be sure to include units with your answers.

18.)

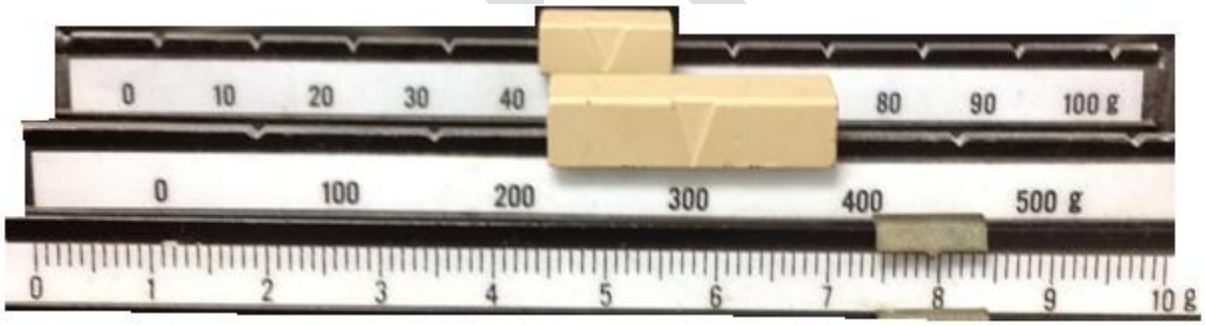

19.)

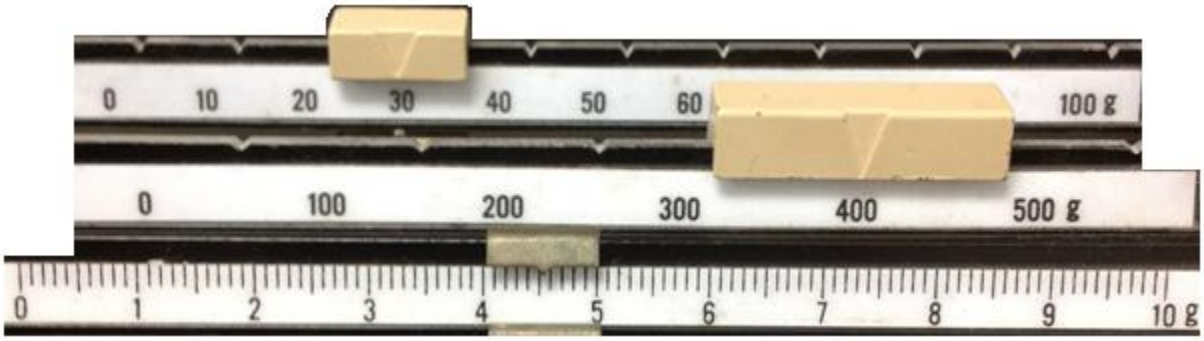